Lesson 6

Math: 数学

What number is one fewer than five?

Let's learn some numbers.

Part 1

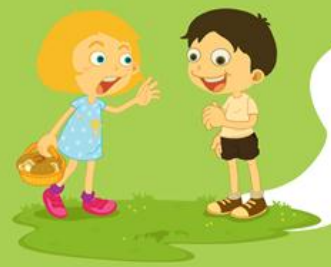

Warm up

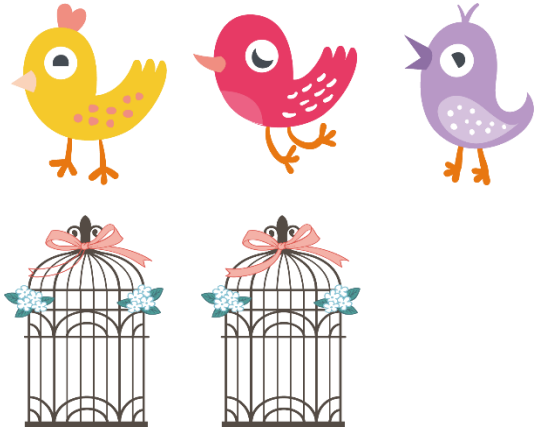

Are there enough cages for all the birds?

Focus on

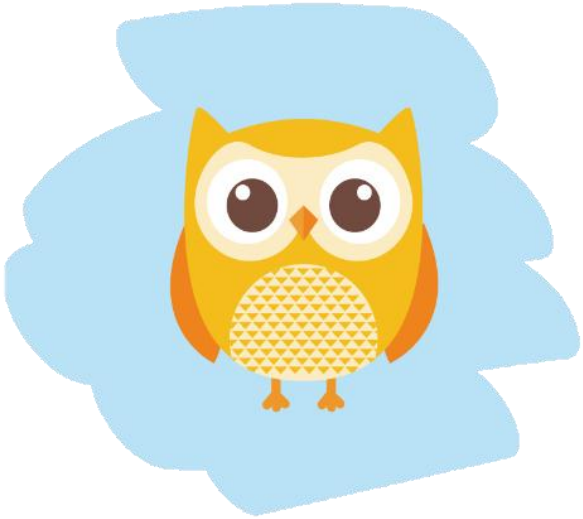

Learn the words.

What is in the picture?

Focus on

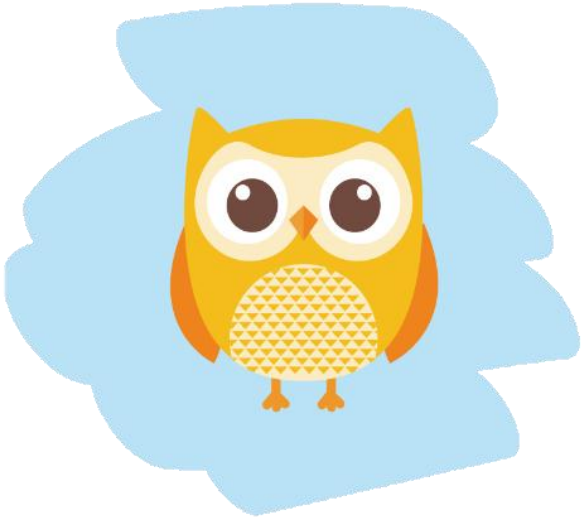

Learn the words.

owl

An owl often acts at night.

Focus on

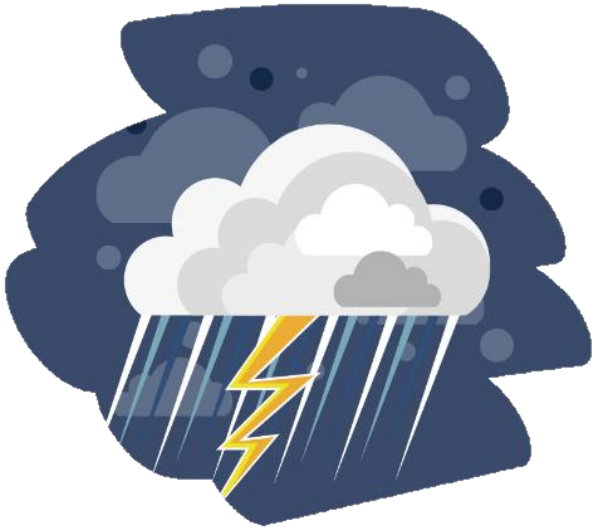

Learn the words.

What is in the picture?

Focus on

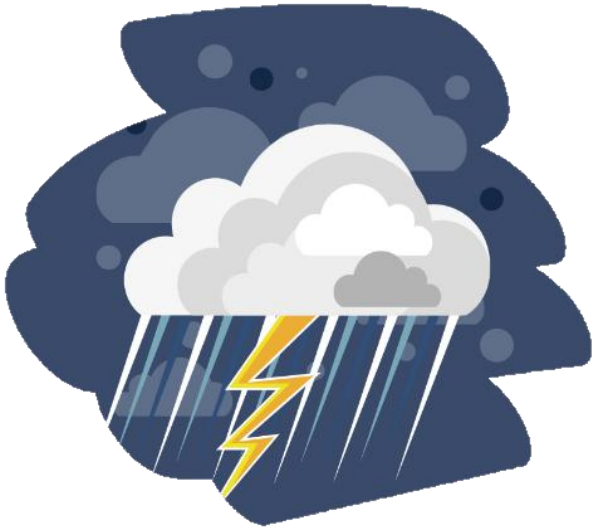

Learn the words.

storm

The storm is coming. Be careful.

Focus on

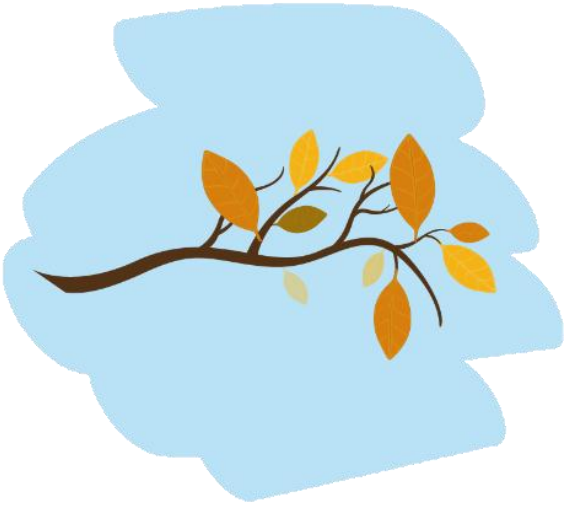

Learn the words.

What is in the picture?

Focus on

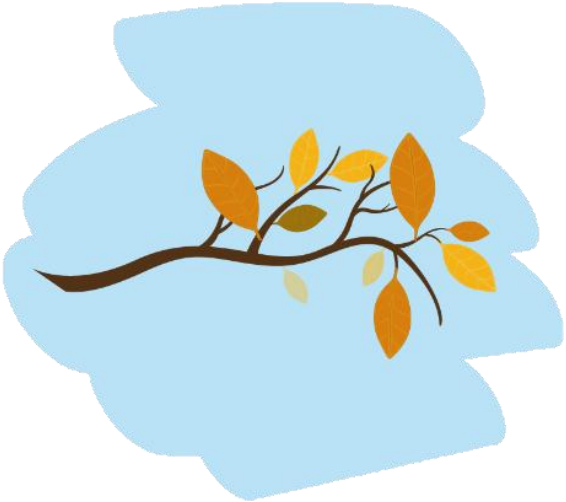

Learn the words.

branch

Leaves grow on the branch.

Focus on

Learn the words.

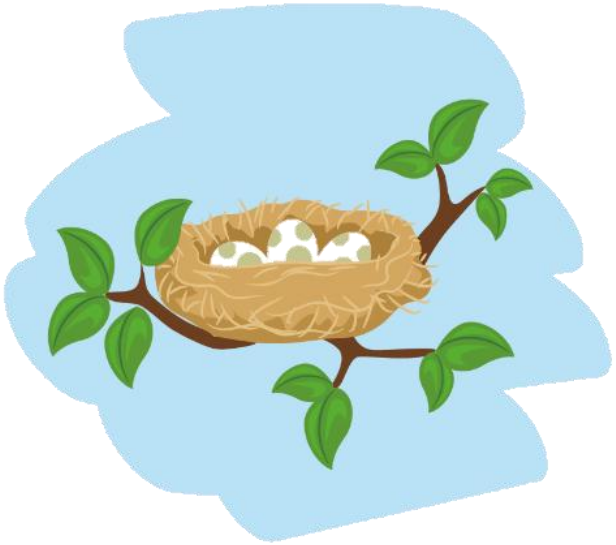

What is on the branch?

Focus on

Learn the words.

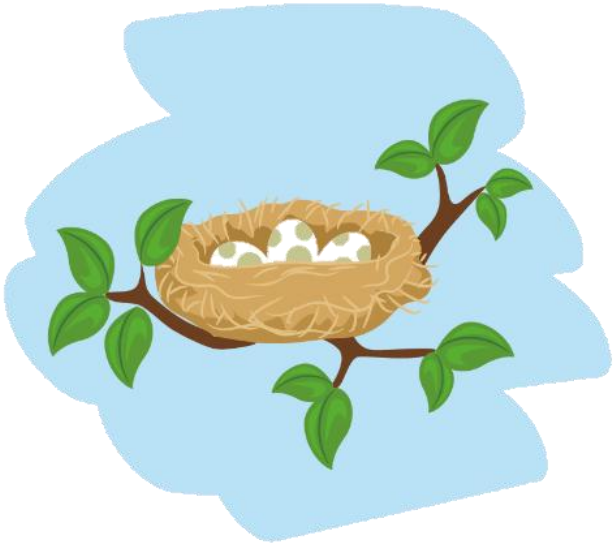

nest

There are three eggs in the nest.

Focus on

Peer Study

Let's see who is the fastest to match the pictures with the words.

A

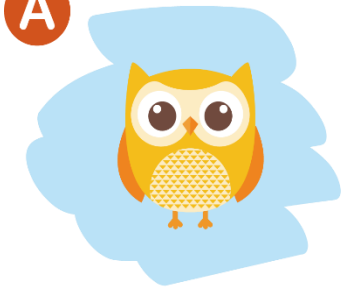

B

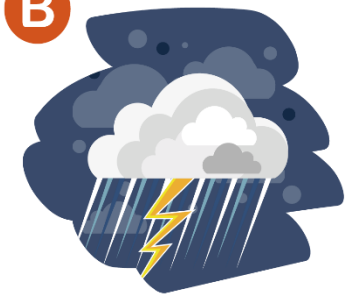

C

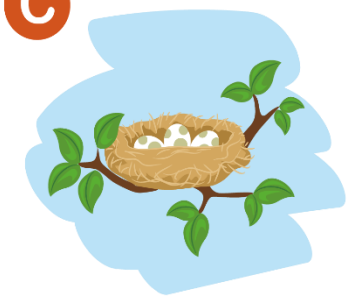

D

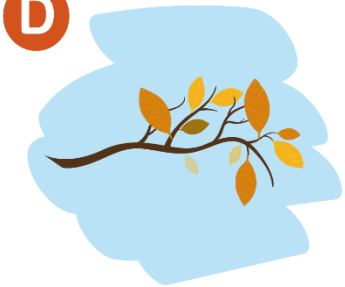

nest

branch

owl

storm

Focus on

Peer Study

Let's see who is the fastest to match the pictures with the words.

A 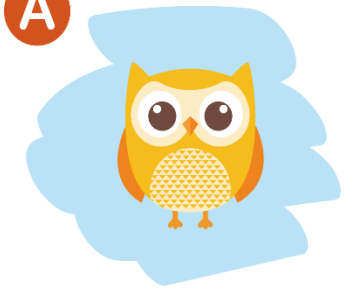

B 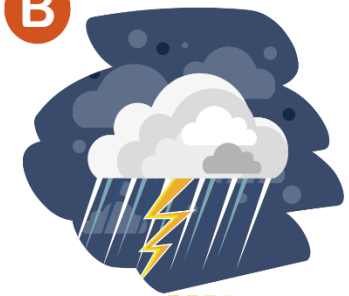

C 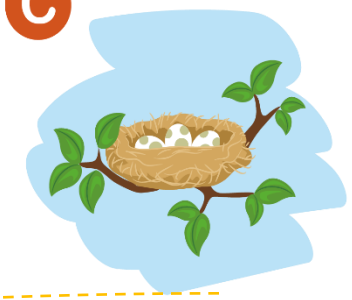

D 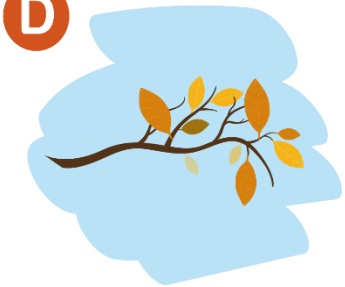

nest

branch

owl

storm

Have fun

Peer Study

Say it as fast as you can.

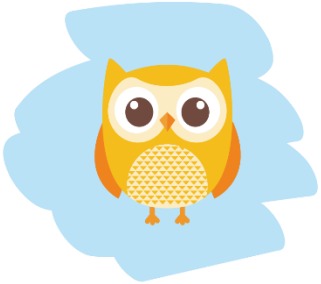

nest

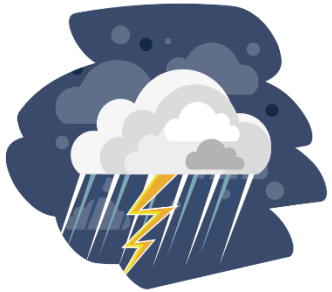

branch

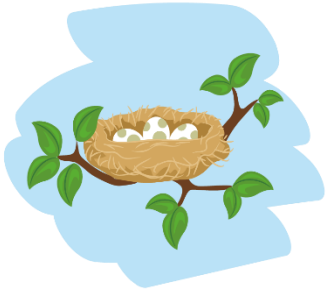

owl

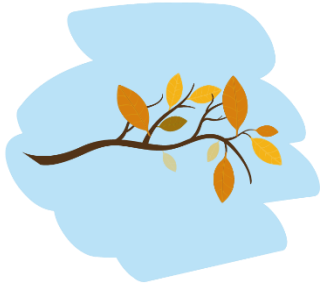

storm

Have fun

Peer Study

Say it as fast as you can.

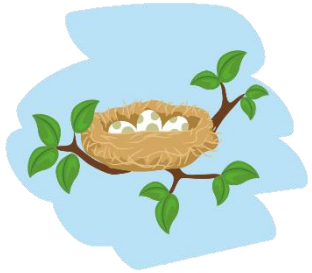

nest

Have fun

Peer Study

Say it as fast as you can.

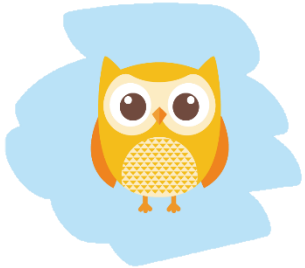

owl

Have fun

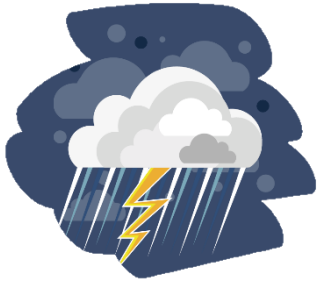

Peer Study

Say it as fast as you can.

storm

Have fun

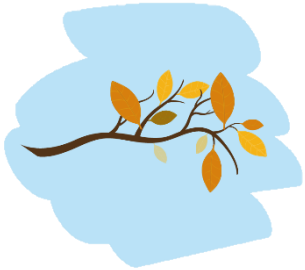

Peer Study

Say it as fast as you can.

branch

Get ready

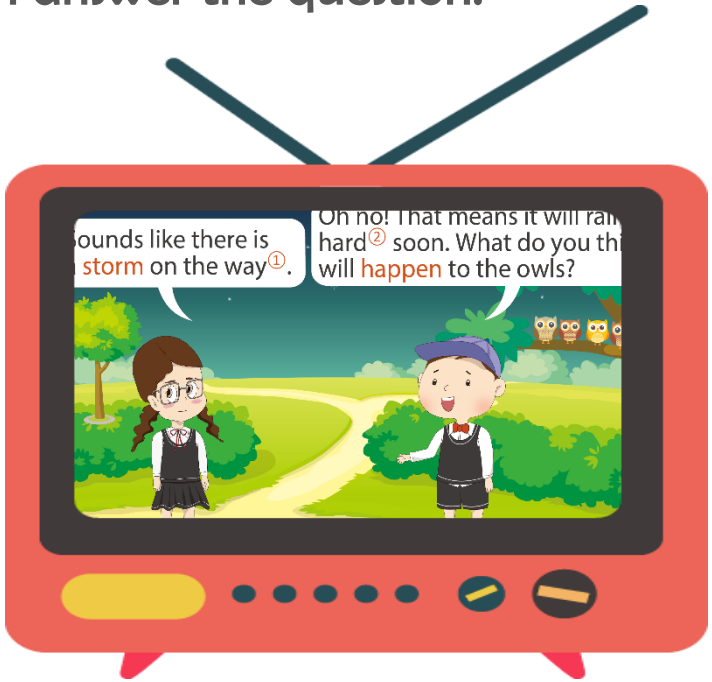

Watch a video, then answer the question.

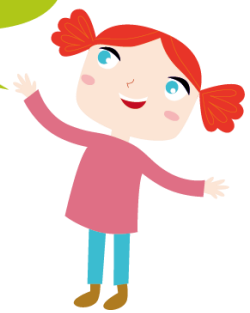

What is on the way?

Get ready

Peer Study

Let's role-play.

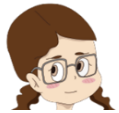

(Mandy and Jimmy are watching owls in the evening.)

Do you want to be Jimmy or Mandy?

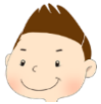

Sounds like there is a storm on the way①.

Oh no, it's going to rain hard②.

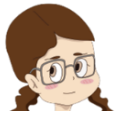

What do you think will happen to the owls ?

I'm not sure. Do you think each owl has a nest ?

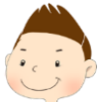

Yes, I think so. Look, one of the 5 owls is flying away. That means there is one fewer owl on the branch.

① on the way: 在途中
② hard: 猛烈地

Get ready

Peer Study

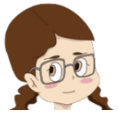

Let's role-play.

Look! The rest③ of the owls are flying away, too.

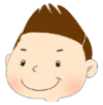

Well, that's good. Each owl will be safe in its nest.

③ rest: 剩余

www.landi.com

Grammar

Peer Study

Role-play and make sentences using the key word.

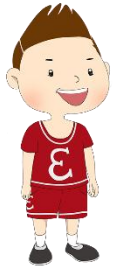

I have 20 friends in school.

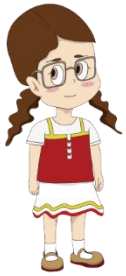

I have 5 fewer friends in school,
so I have 15 friends.

fewer...
（比较级）更少地 ……

Check here

Peer Study

1. Role-play and complete the conversations.

1. A: What number is one fewer than 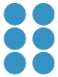 ?
   B: One fewer than 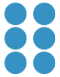 is ____.

2. A: What number is one fewer than 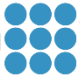 ?
   B: One fewer than 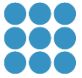 is ____.

3. A: What number is one fewer than 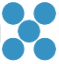 ?
   B: One fewer than 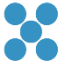 is ____.

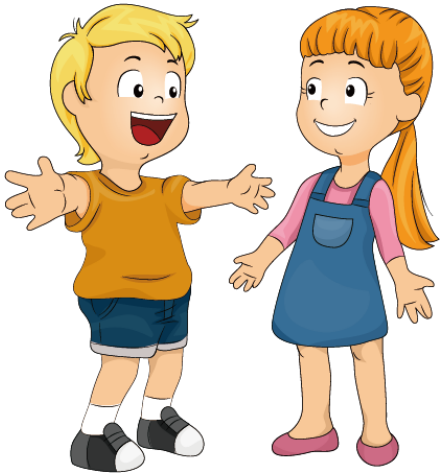

Check here

Peer Study

1. Role-play and complete the conversations.

1. A: What number is one fewer than 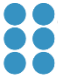 ?
   B: One fewer than 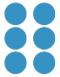 is __5__.

2. A: What number is one fewer than 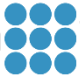 ?
   B: One fewer than 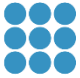 is __8__.

3. A: What number is one fewer than 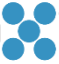 ?
   B: One fewer than 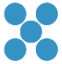 is __4__.

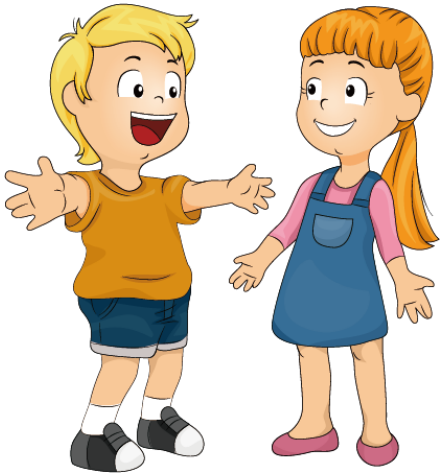

Check here

Peer Study

2. Choose the correct answers, then invite your partner to check them.

1.

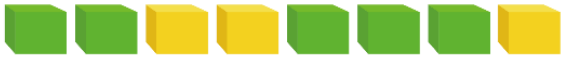

Are there more green blocks or yellow blocks?

A. green blocks B. yellow blocks

2.

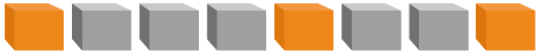

Are there fewer gray blocks or orange blocks?

A. gray blocks B. orange blocks

Check here

Peer Study

2. Choose the correct answers, then invite your partner to check them.

1.

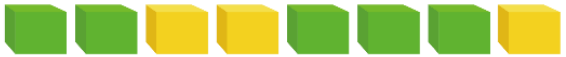

Are there more green blocks or yellow blocks?

A. green blocks B. yellow blocks

2.

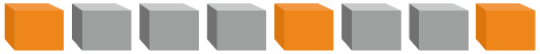

Are there fewer gray blocks or orange blocks?

A. gray blocks B. orange blocks

Homework

1. Listen to the “Branch out” recording from Lesson 6 Part 2, then repeat.

2.

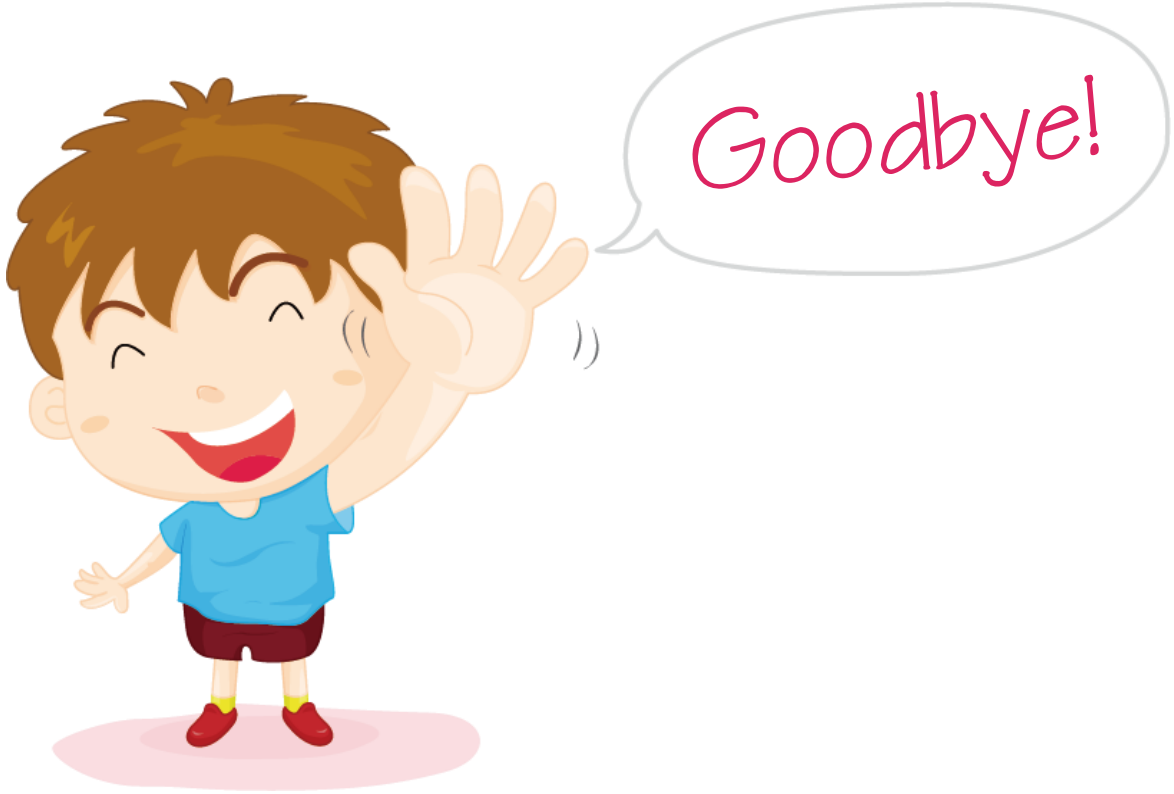

Fill in the table with correct numbers. Compare your answers with your partner.
用正确的数字填写表格。然后把你的答案和同伴进行对比吧！

What number is …	one fewer than five	three fewer than ten	two fewer then six	six fewer than twelve.
	e.g. four			

Goodbye!